Social Studies: Map Coordinates

Name: _____

Date: _____

	A	B	C	D
1				
2				
3				
4				

📍 **Instructions: Find the grid location and color the picture.**

- [ ] 1. **Find A1 (Forest)**. Color the tree **GREEN** . 🖍️
- [ ] 2. **Find C1 (House)**. Color the house **RED** . 🖍️
- [ ] 3. **Find B2 (Boat)**. Color the boat **BLUE** . 🖍️
- [ ] 4. **Find D2 (School)**. Color the school **ORANGE** . 🖍️
- [ ] 5. **Find A3 (Car)**. Color the car **PURPLE** . 🖍️
- [ ] 6. **Find D4 (Flower)**. Color the flower **YELLOW** . 🖍️